TRENINGSOPPGAVER 7

1...

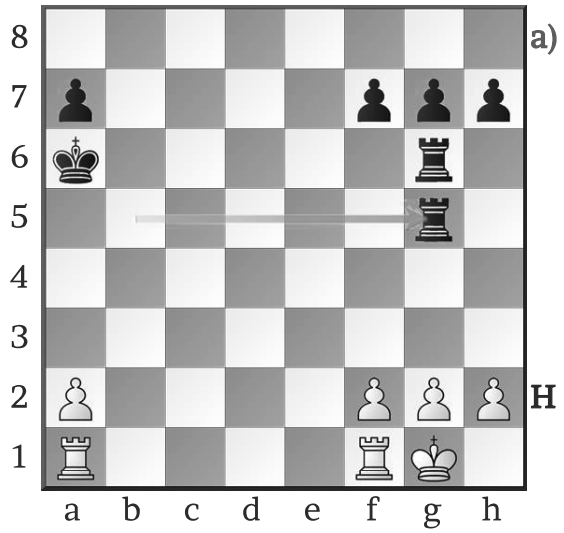

Tbg5 Hvordan vil du forsvare deg?

Svar:

Diagram 74

1...

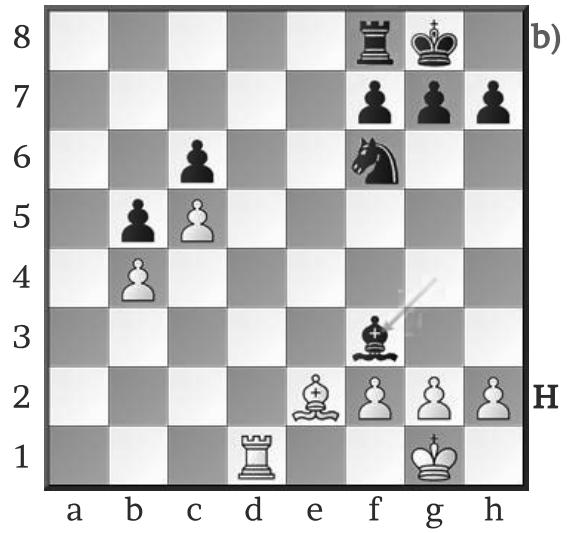

Lxf3 Hvilken brikke bør hvit ta tilbake med?

Svar:

Diagram 75

1.

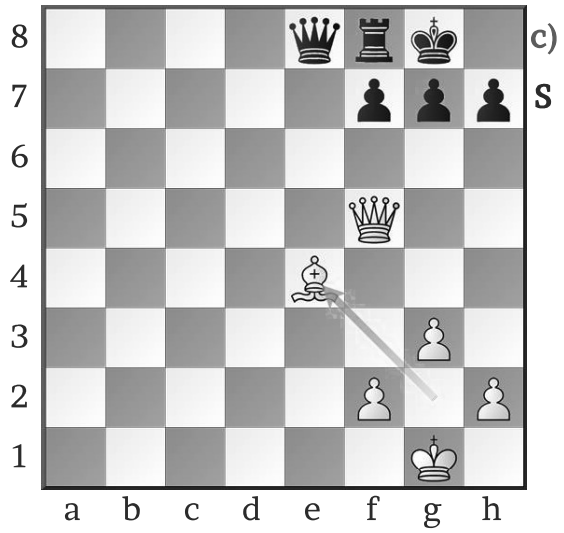

Le4 Hvilket trekk bør svart velge?

Svar:

Diagram 76

1.

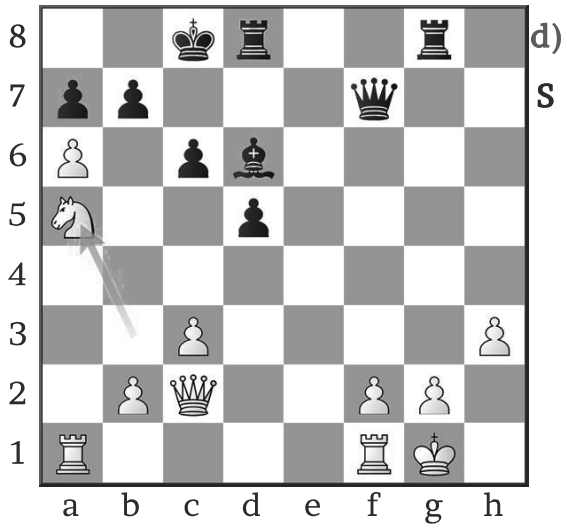

Sa5? Hvordan vil du fortsette med svart?

Svar:

Diagram 77