TRENINGSOPPGAVER 2

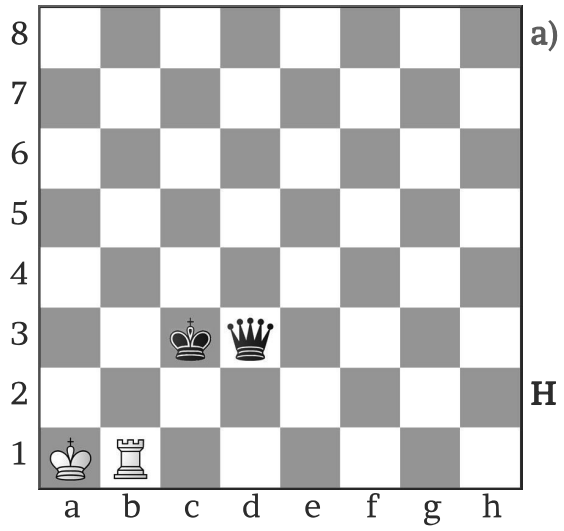

Hvilket trekk velger du?

Svar:

Diagram 25

Hvilket trekk velger du?

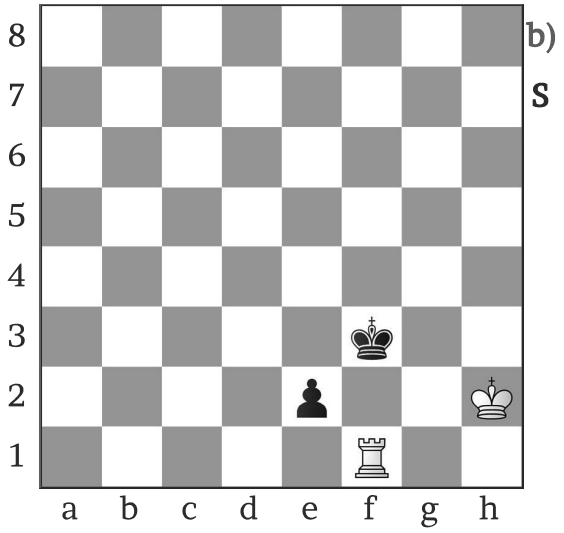

Svar:

Diagram 26

Hvilket trekk velger du?

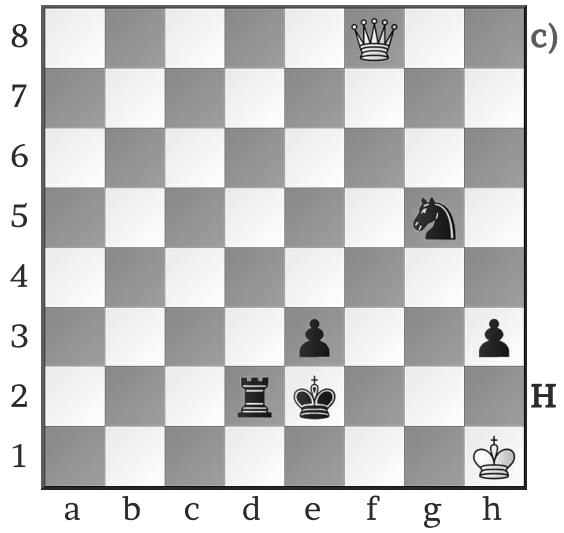

Svar:

Diagram 27

Hvilket trekk velger du?

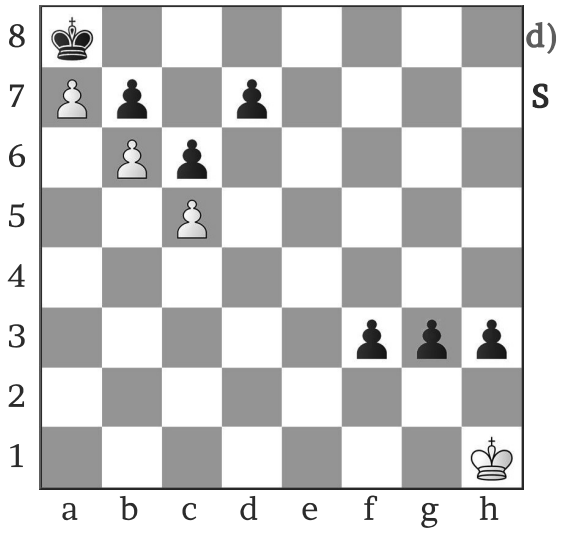

Svar:

Diagram 28