TRENINGSOPPGAVER 8

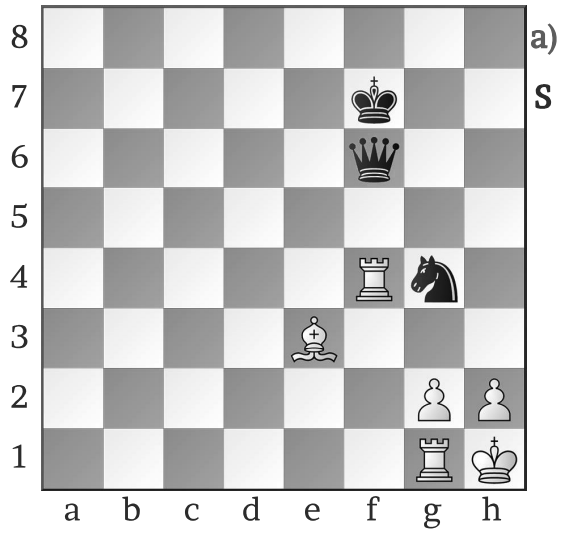

Hvilket trekk velger du?

Svar:

Diagram 113

Hvilket trekk velger du?

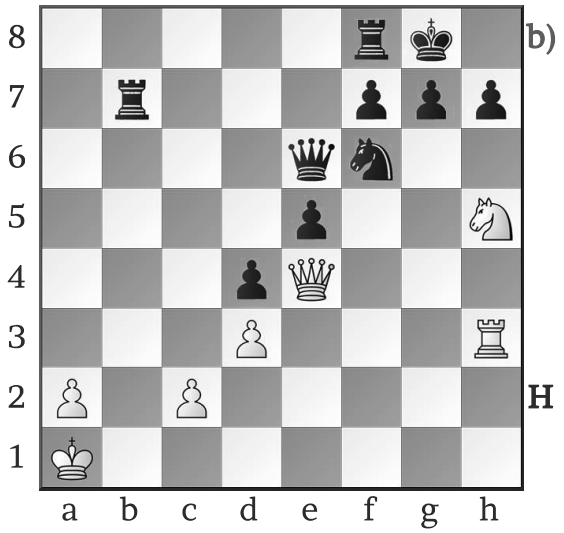

Svar:

Diagram 114

Hvilket trekk velger du?

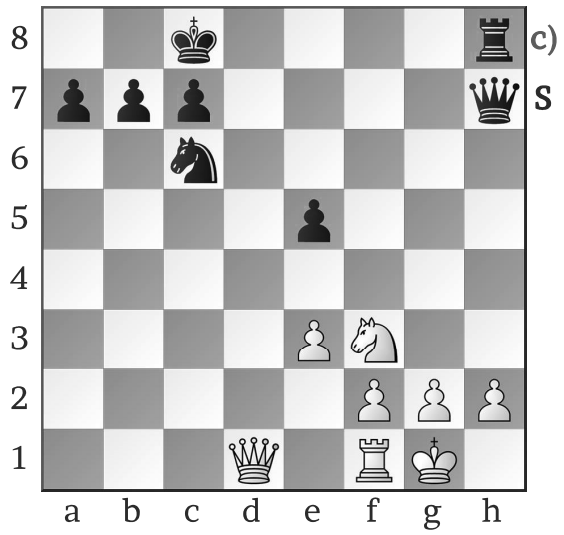

Svar:

Diagram 115

Hvilket trekk velger du?

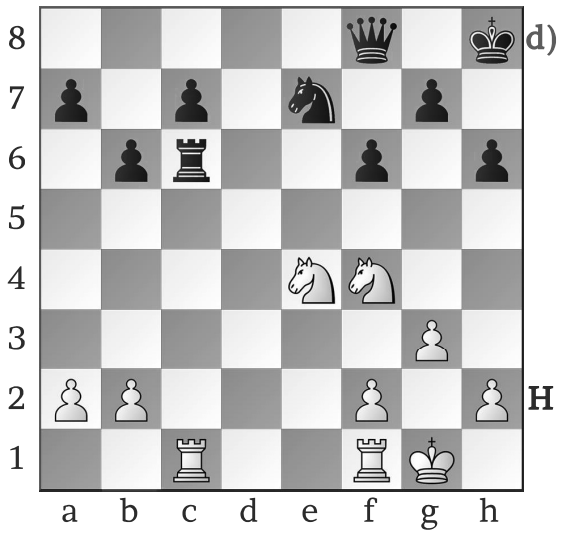

Svar:

Diagram 116