# TRENINGSOPPGAVER 1

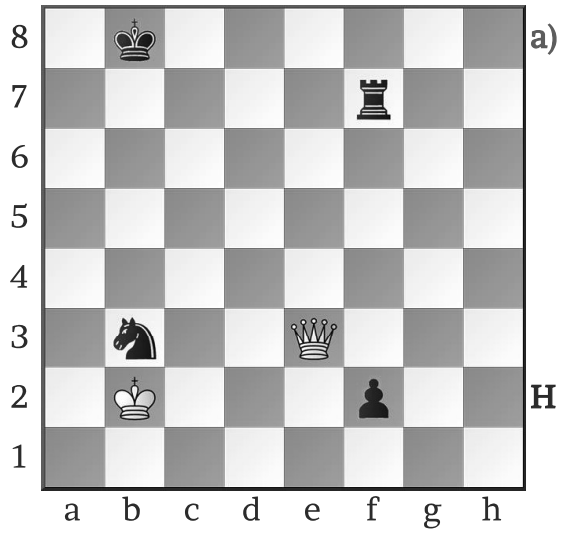

Hvilket trekk velger du?

Svar:

*Diagram 16*

Hvilket trekk velger du?

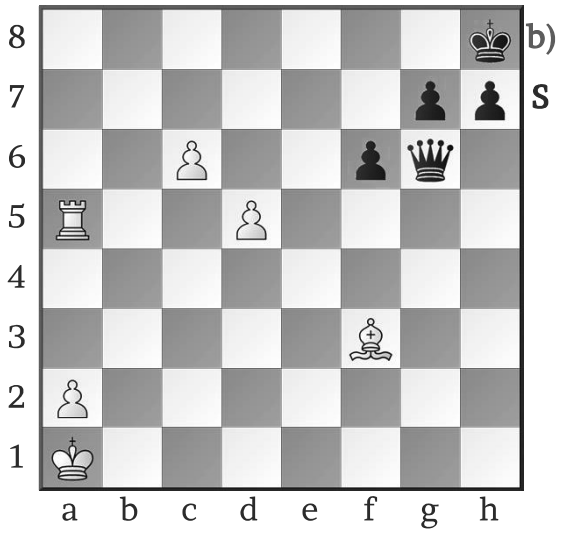


Svar:

*Diagram 17*

Hvilket trekk velger du?

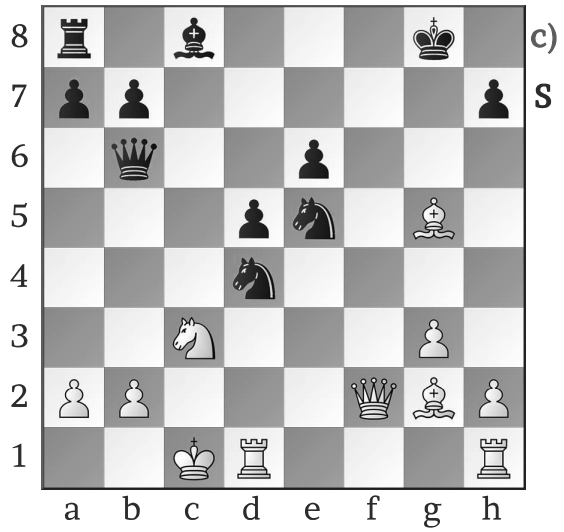


Svar:

*Diagram 18*

Hvilket trekk velger du?

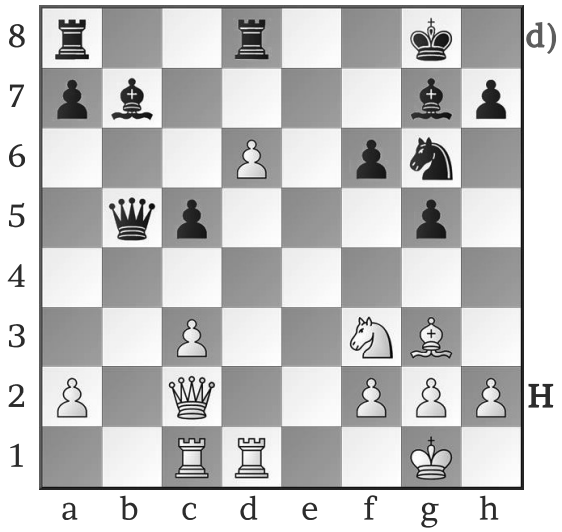


Svar:

*Diagram 19*