TRENINGSOPPGAVER 2

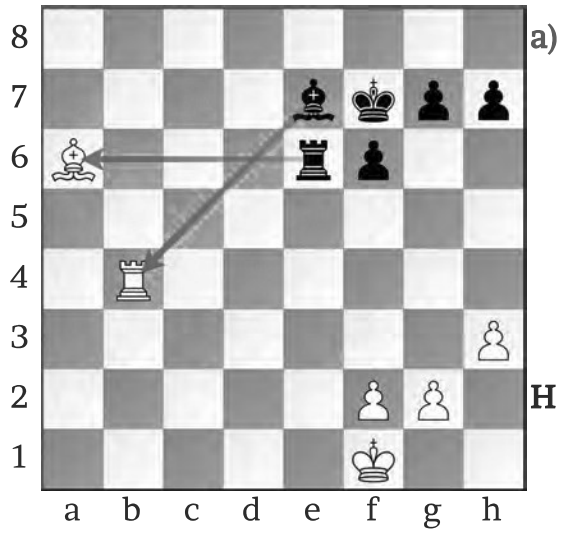

Hvilket trekk gjør at hvit ikke mister en offiser?

Svar:

Diagram 52

Hvilket trekk gjør at hvit ikke mister noe som helst?

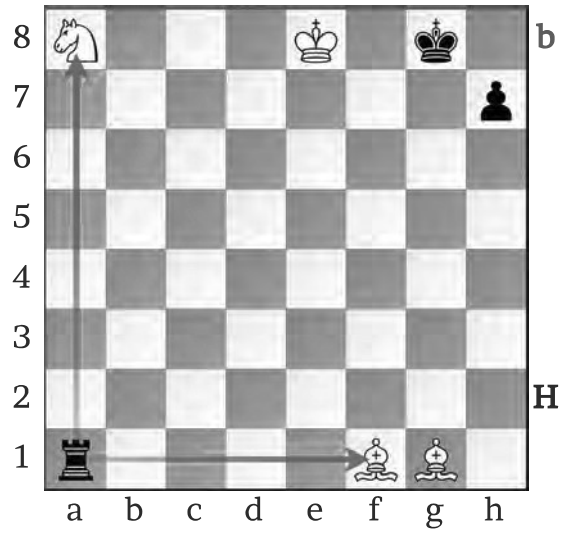

Svar:

Diagram 53

Hvilket trekk gjør at hvit vinner partiet?

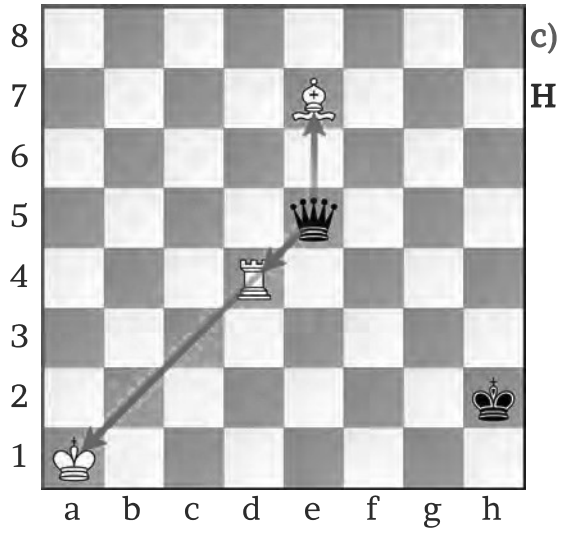

Svar:

Diagram 54

Hvilket trekk gjør at svart holder remis?

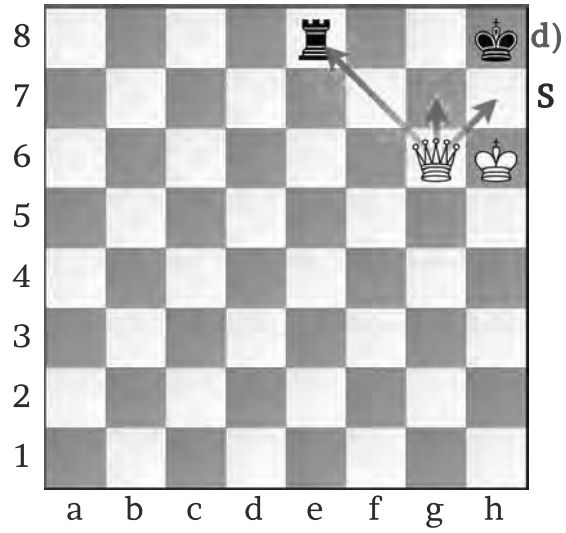

Svar:

Diagram 55