TRENINGSOPPGAVER 5

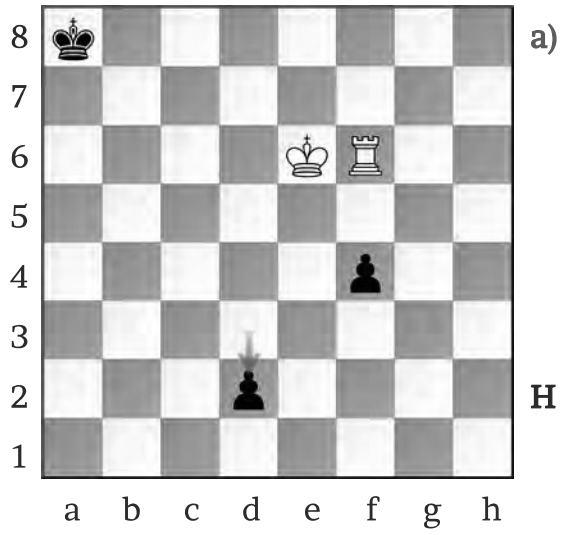

Hvilket trekk holder remis?

Svar:

Diagram 145

Hvilket trekk holder remis?

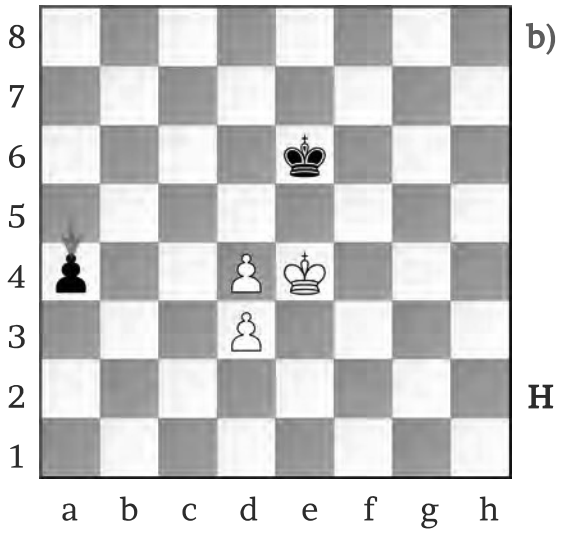

Svar:

Diagram 146

Hvilket trekk holder remis?

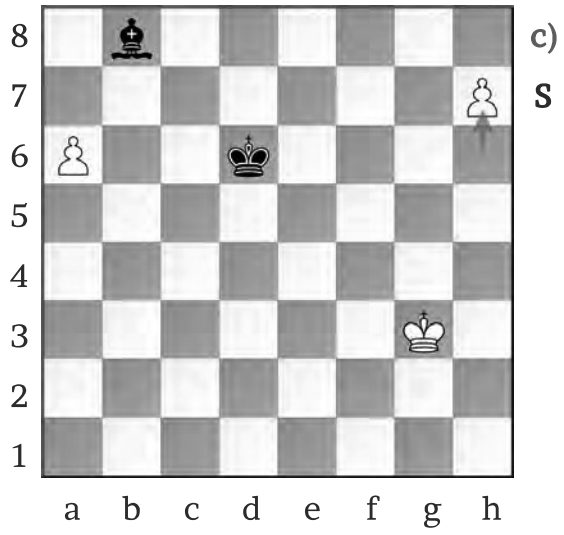

Svar:

Diagram 147

Hvilket trekk holder remis?

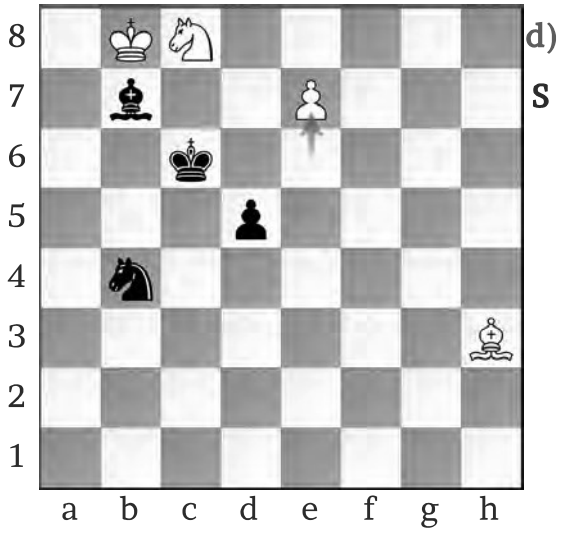

Svar:

Diagram 148