TRENINGSOPPGAVER 6

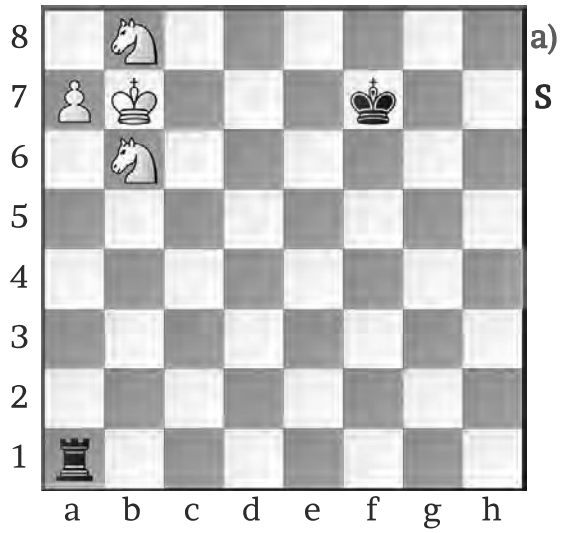

Hvilket trekk holder remis?

Svar:

Diagram 165

Hvilket trekk holder remis?

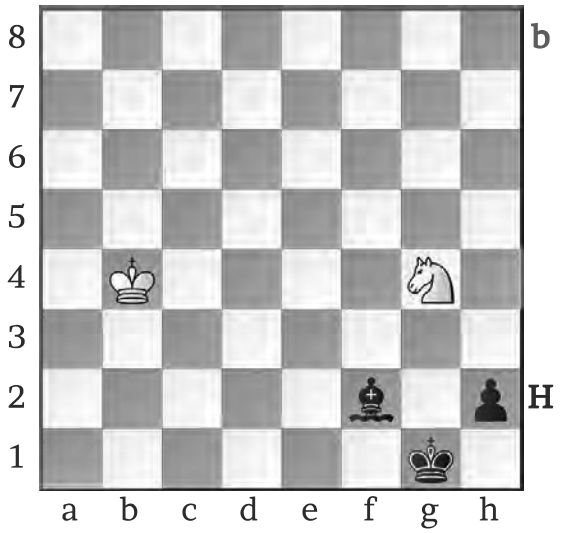

Svar:

Diagram 166

Hvilket trekk holder remis?

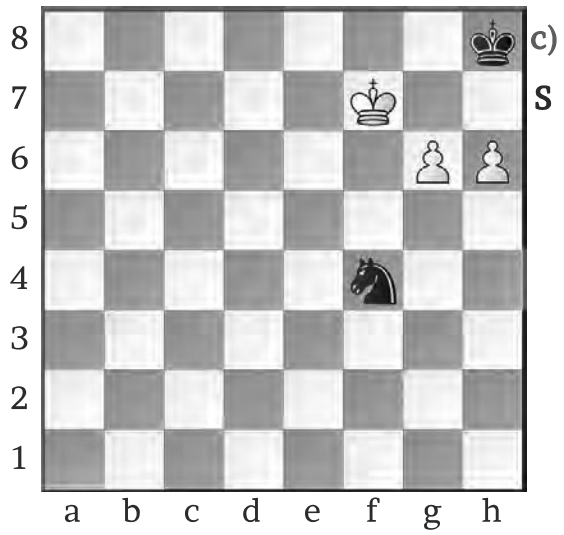

Svar:

Diagram 167

Hvilket trekk holder remis?

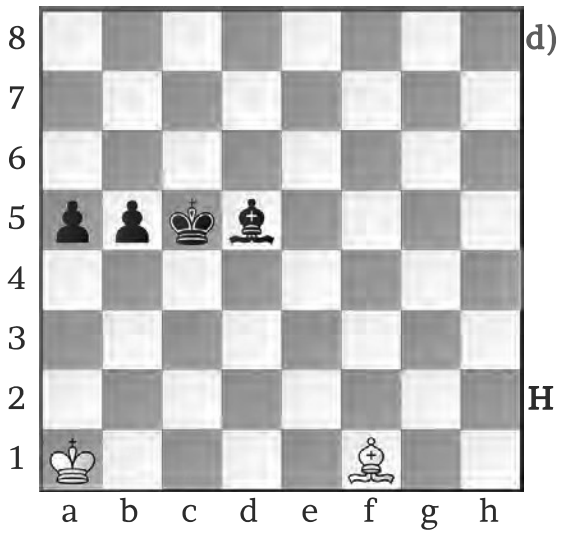

Svar:

Diagram 168