TRENINGSOPPGAVER 5

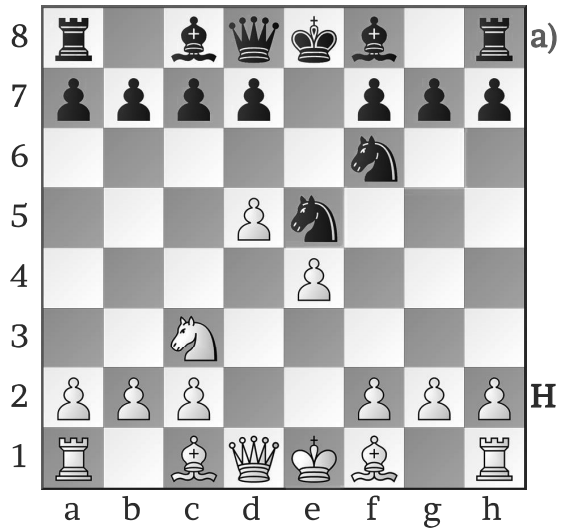

Hvilket bondetrekk vinner et tempo?

Svar:

Diagram 133

Hvilket trekk velger du?

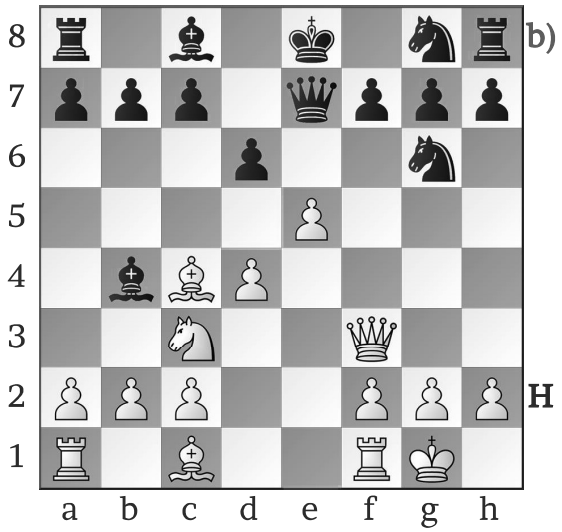

Svar:

Diagram 134

Hvilket trekk gjør at svart kan rokere i neste trekk?

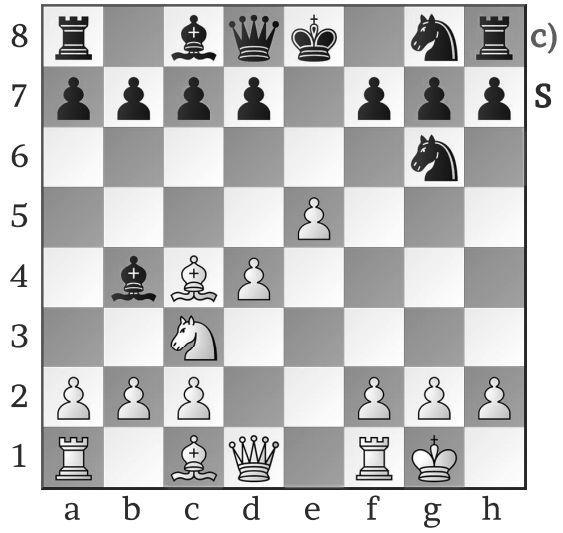

Svar:

Diagram 135

Bør svart ta løperen på g5?

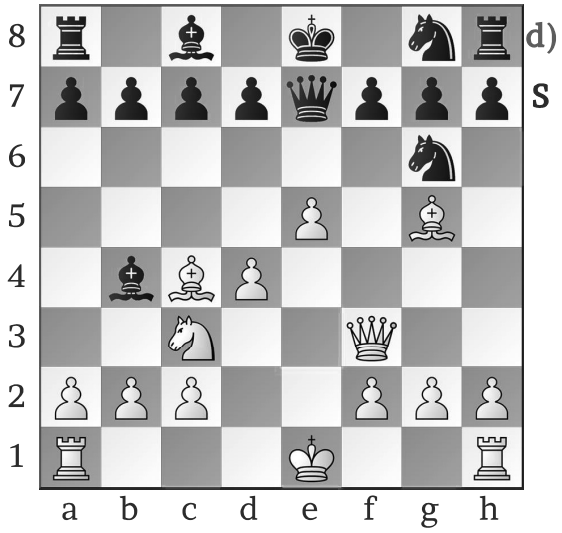

Svar:

Diagram 136